Name: _____ Primary 5-a-day Bronze

5th July

$$\begin{array}{r} 4\ 8 \\ +\ 2\ 6 \\ \hline \end{array}$$

$\frac{1}{2}$ of 46

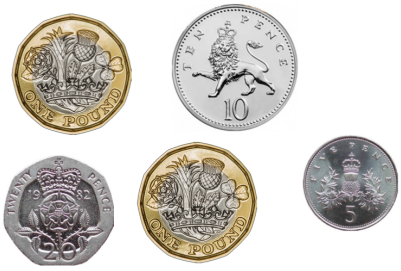

Sophie has £2.70
Lily has these coins.

How much **more** money does Sophie have than Lily?

Write 11 in Roman numerals

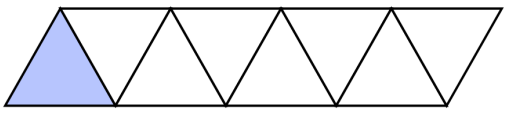

Holly wants to shade $\frac{3}{4}$ of this shape.

She has shaded **1** triangle.

How many **more** triangles must she shade so that $\frac{3}{4}$ is shaded?

© Corbettmaths 2017